WALT: categorise the angles

# Angle Sort

| Acute Angle<br><br>The angle measures between _____ and _____. | Obtuse Angle<br><br>The angle measures between _____ and _____. | Straight Angle<br><br>The angle measures at _____. | Right Angle<br><br>The angle measures at _____. |
|---|---|---|---|
| 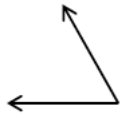 | 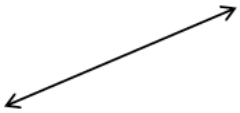 | 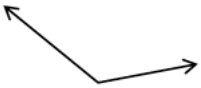 | 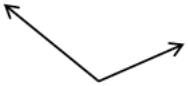 |
| 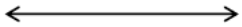 | 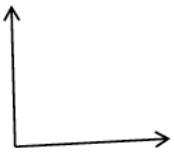 | 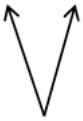 | 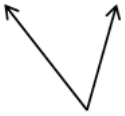 |
| 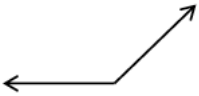 | 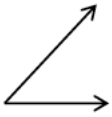 | 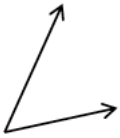 | 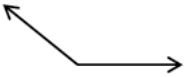 |
| 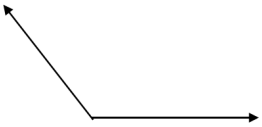 | 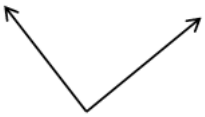 | 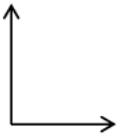 | 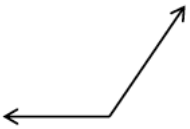 |
| 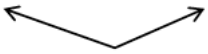 | 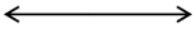 | 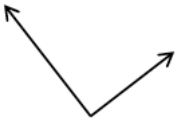 | 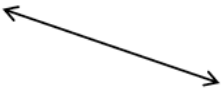 |
| 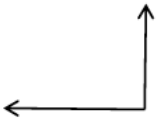 | 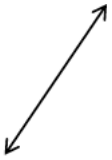 | 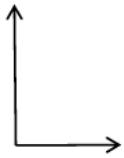 | 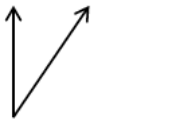 |

| Reflex Angle<br><br>The angle measures between _____ and _____. | Can you give some examples of when you might see a reflex angle? |
|---|---|

WALT: categorise the angles

# Angle Sort

| Smaller than a Right Angle | Bigger than a Right Angle | Straight Angle | Right Angle |
|---|---|---|---|
| 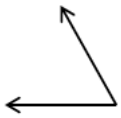 | 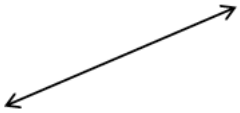 | 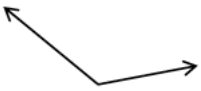 | 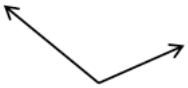 |
| 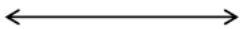 | 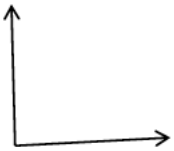 | 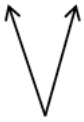 | 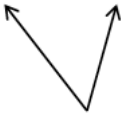 |
| 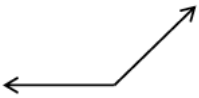 | 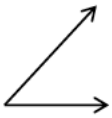 | 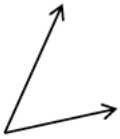 | 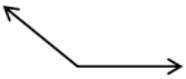 |
| 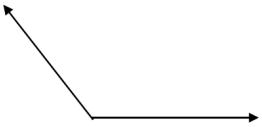 | 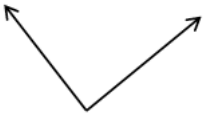 | 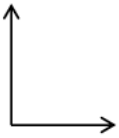 | 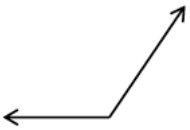 |
| 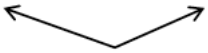 | 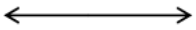 | 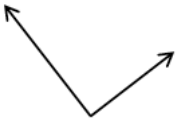 | 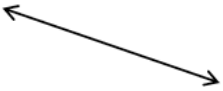 |
| 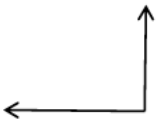 | 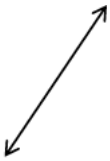 | 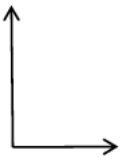 | 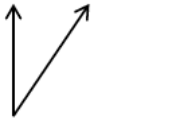 |

| Reflex Angle | Can you give some examples of when you might see a reflex angle? |
|---|---|
| The angle measures between _____ and _____. | |